Name Date

WHICH HAS LEAST? SHEET 1

Circle the group with the least.

Example	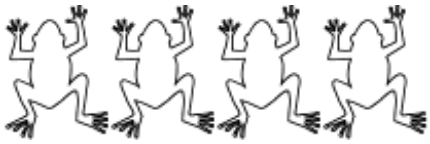	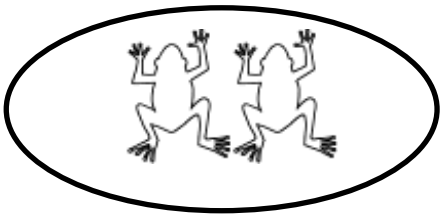
1)	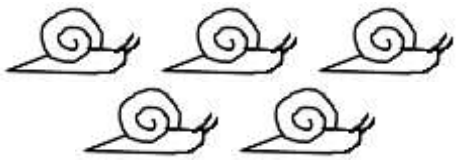	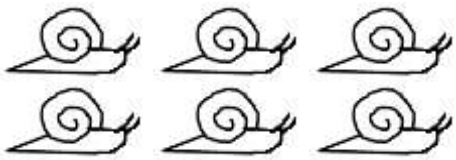
2)	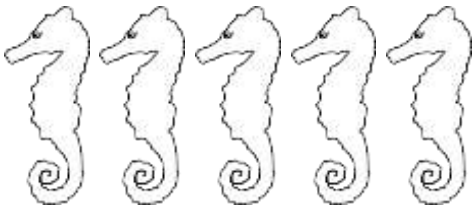	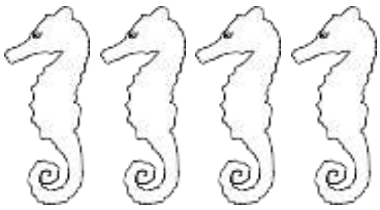
3)	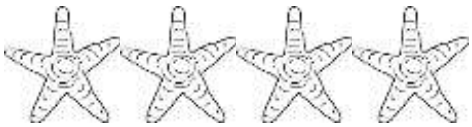	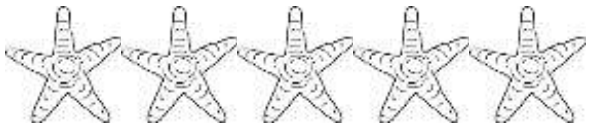
4)	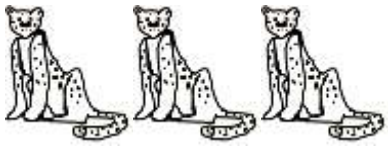	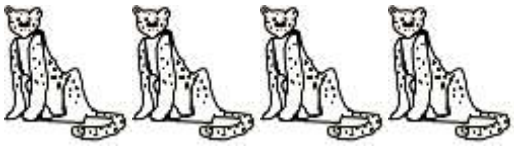
5)	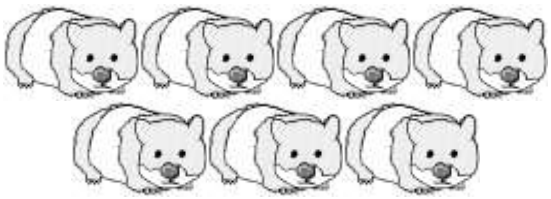	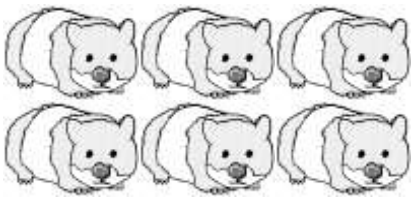

Free Math sheets, Math games and Math help
MATH-SALAMANDERS.COM

Name Date

WHICH HAS LEAST? SHEET 1 ANSWERS

Circle the group with the least.

Example	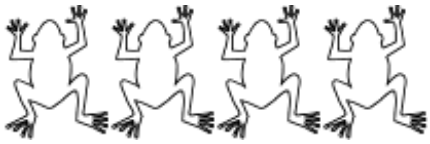	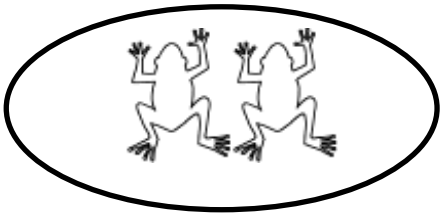
1)	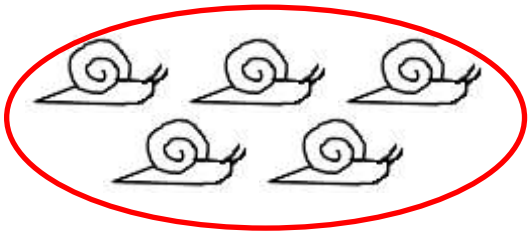	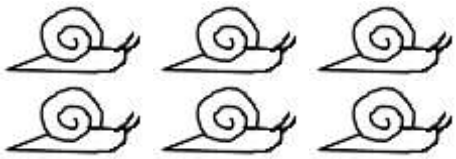
2)	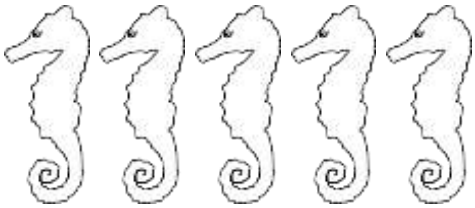	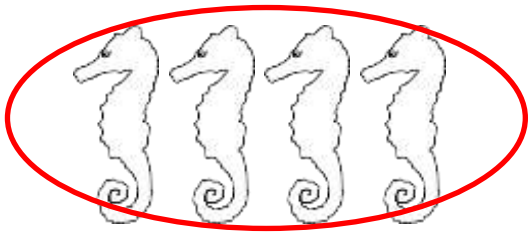
3)	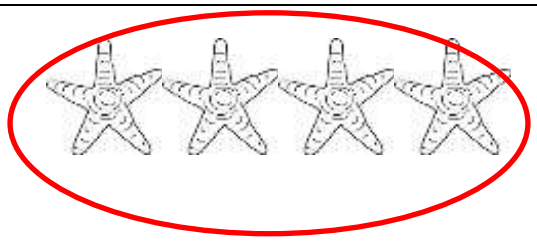	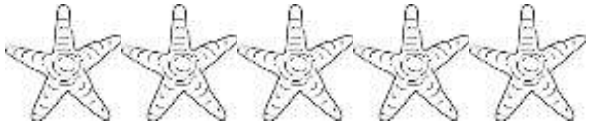
4)	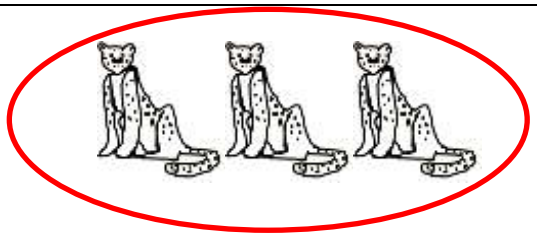	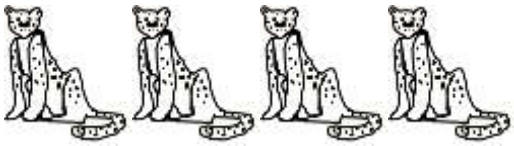
5)	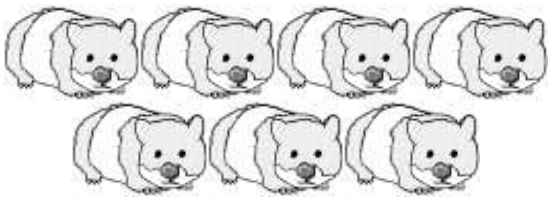	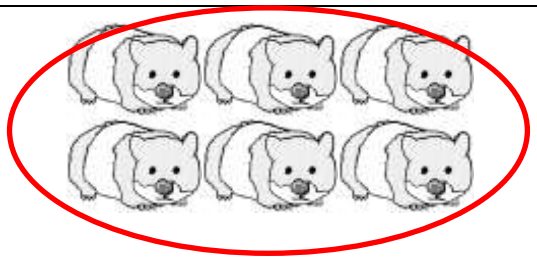

Free Math sheets, Math games and Math help
MATH-SALAMANDERS.COM