Number Bonds to 20

Can you find the missing number bond to make 20?

5

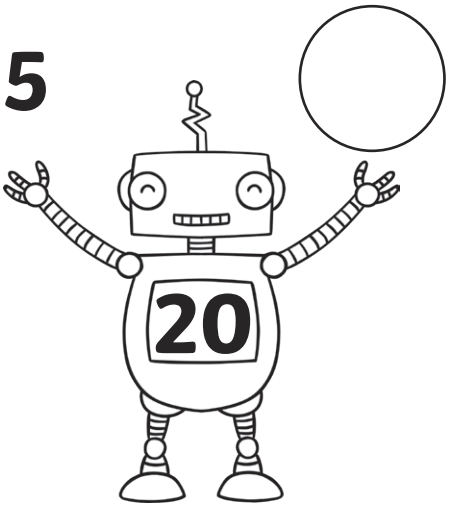

13

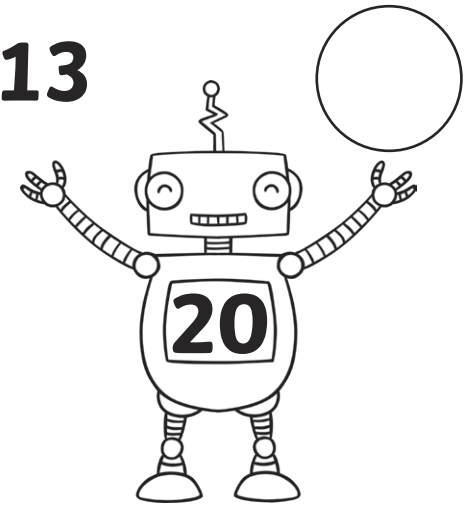

10

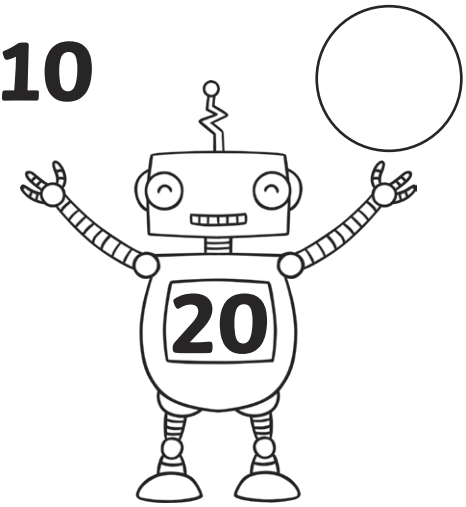

14

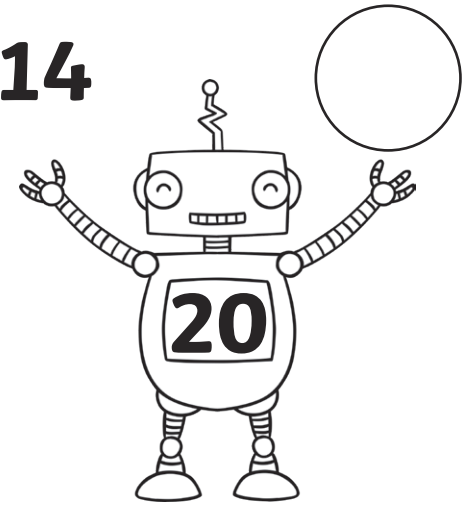

3

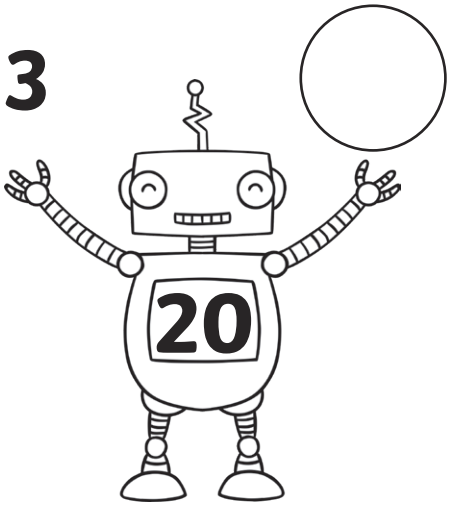

19

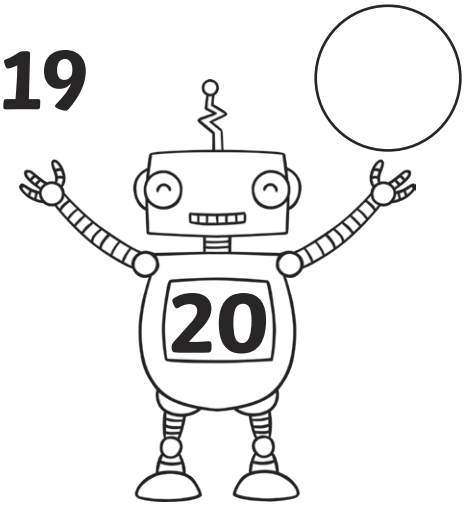

6

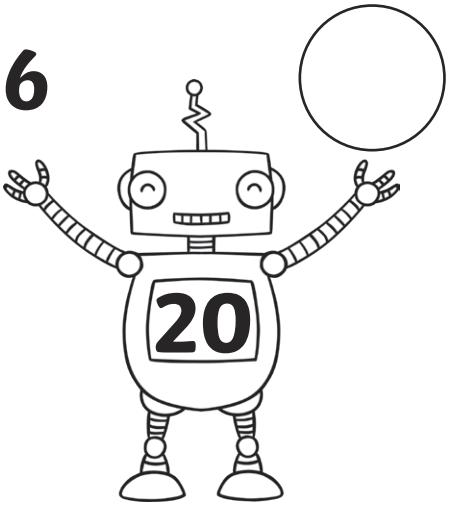

16

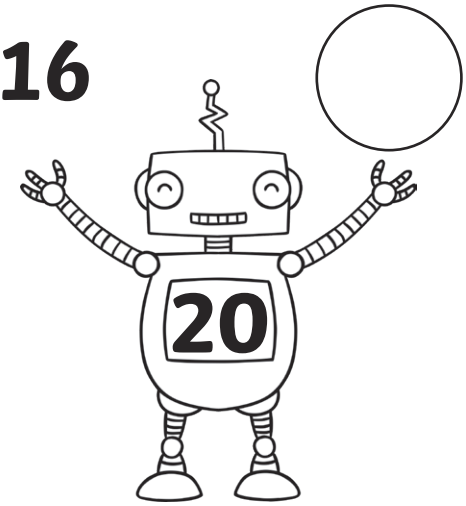

8

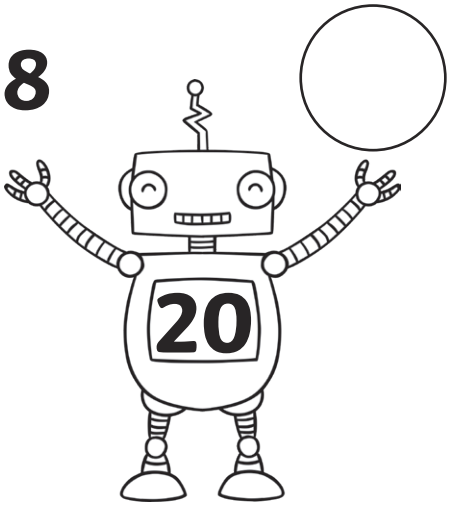